Oxford Cambridge and RSA

Monday 23 May 2022 – Morning

GCSE (9–1) Geography B (Geography for Enquiring Minds)

J384/01 Our Natural World

Resource Booklet

Time allowed: 1 hour

601268023 3

INSTRUCTIONS

- Do **not** send this Resource Booklet for marking. Keep it in the centre or recycle it.

INFORMATION

- This document has **8** pages.

© OCR 2022 [601/8224/6]
DC (NF/CB) 301094/5

OCR is an exempt Charity

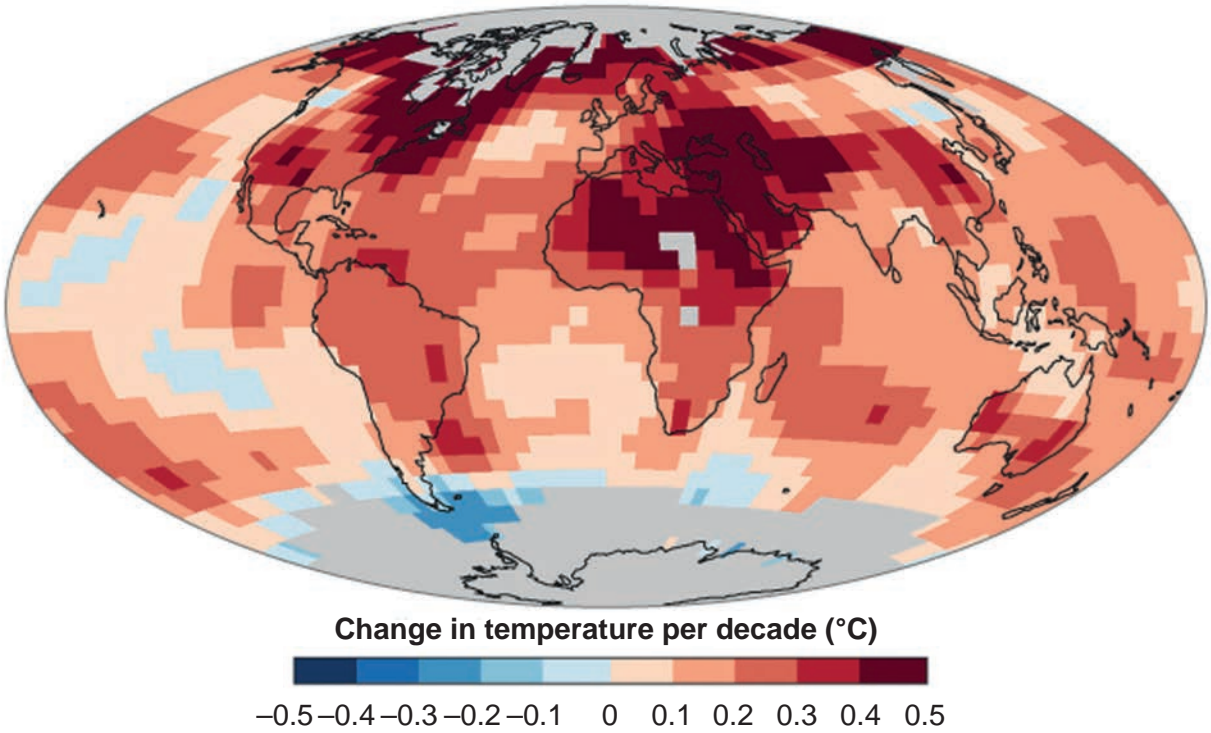

Fig. 1 Global temperature trends from 1988 to 2017

© OCR 2022

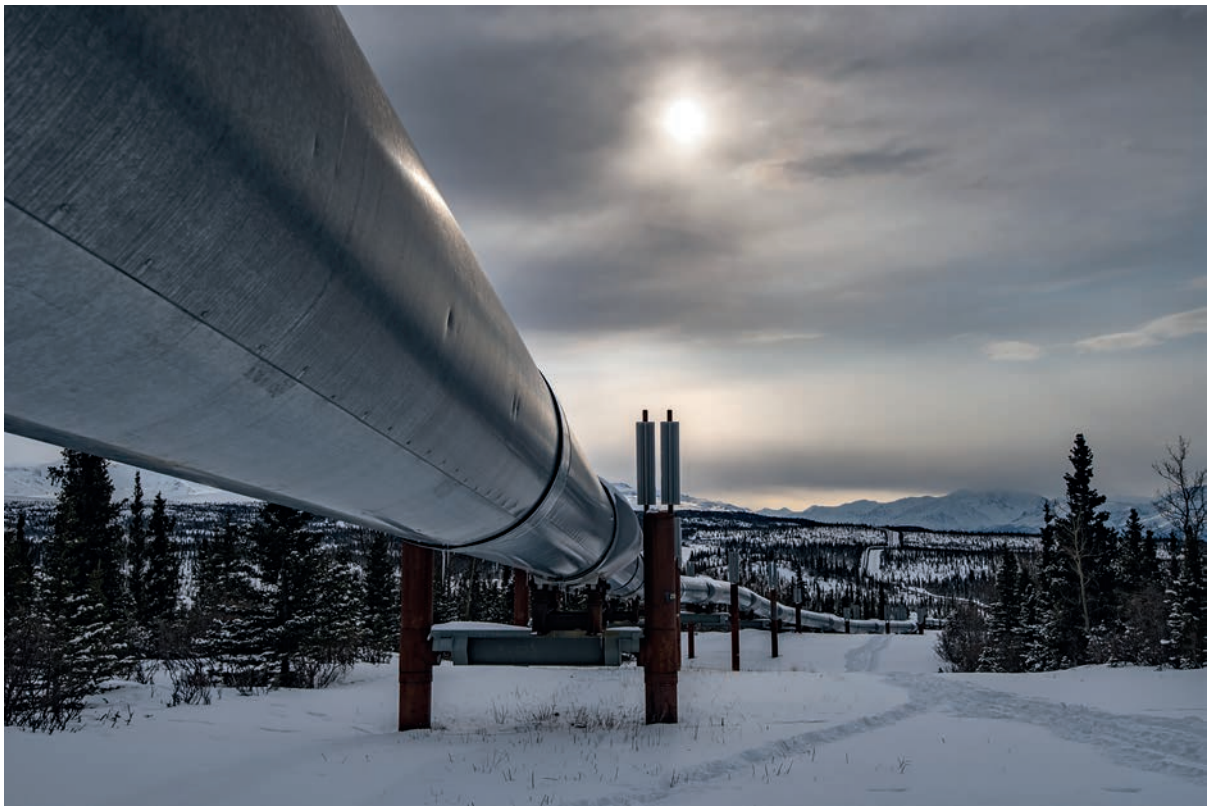

Fig. 2 An image of the Trans-Alaska oil pipeline in North America

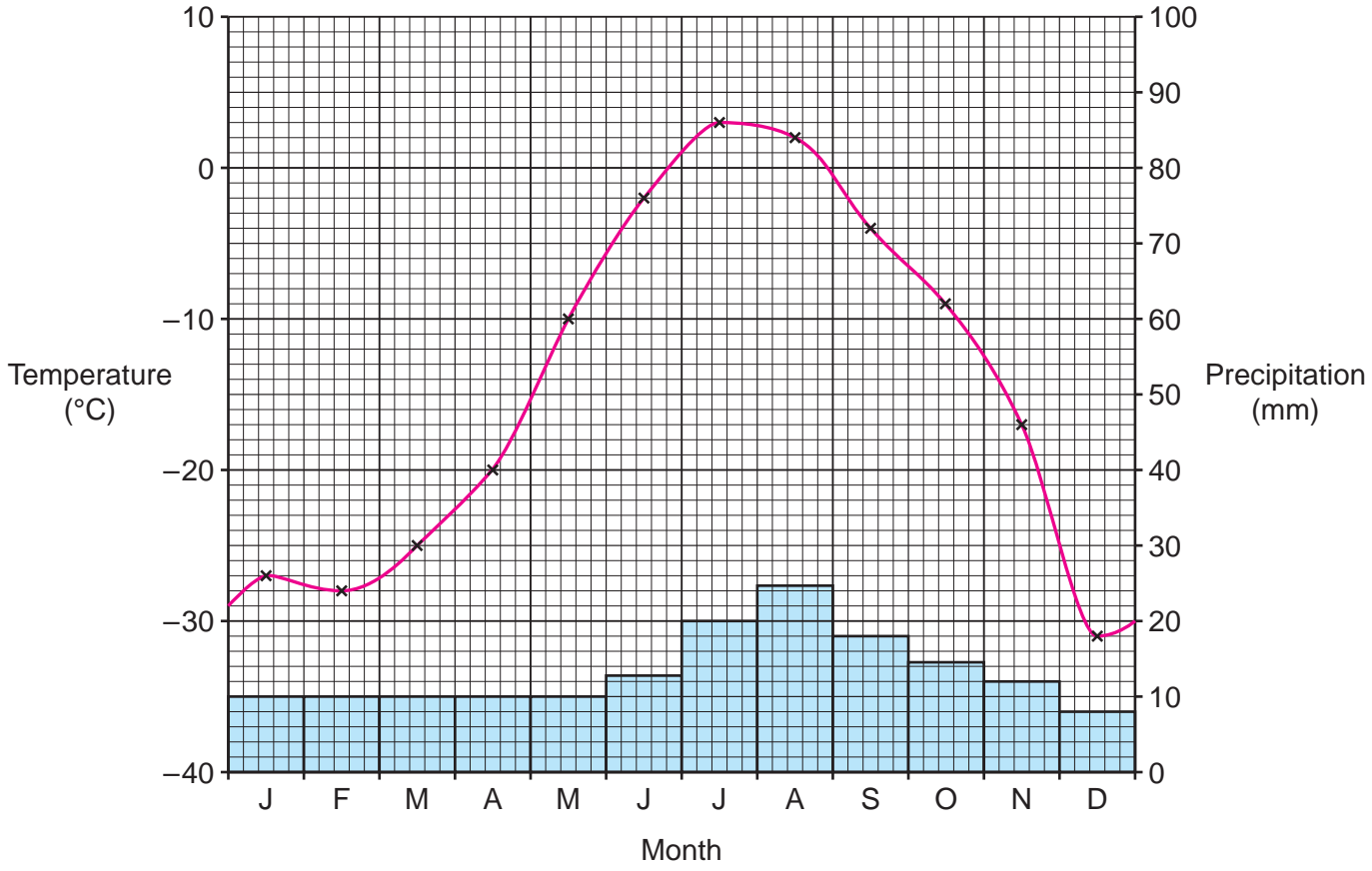

Fig. 3 Climate graph for a polar region location

Fig. 4 An aerial view of rainforest deforestation

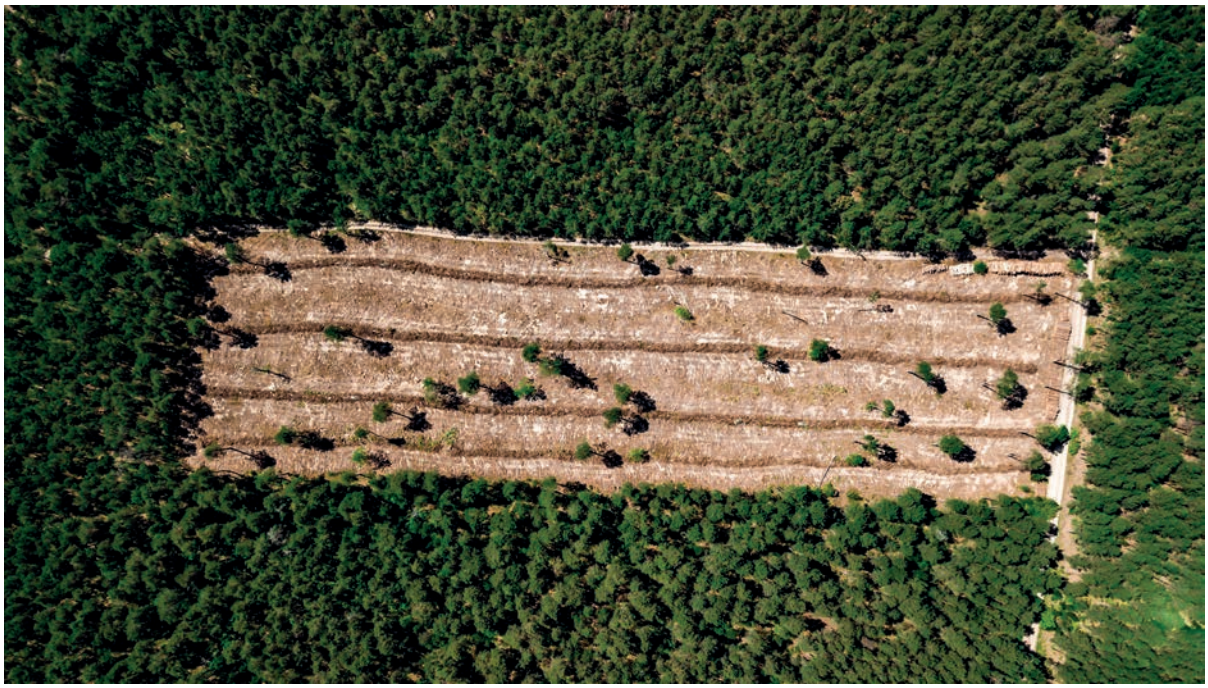

Scale: 0 25 m

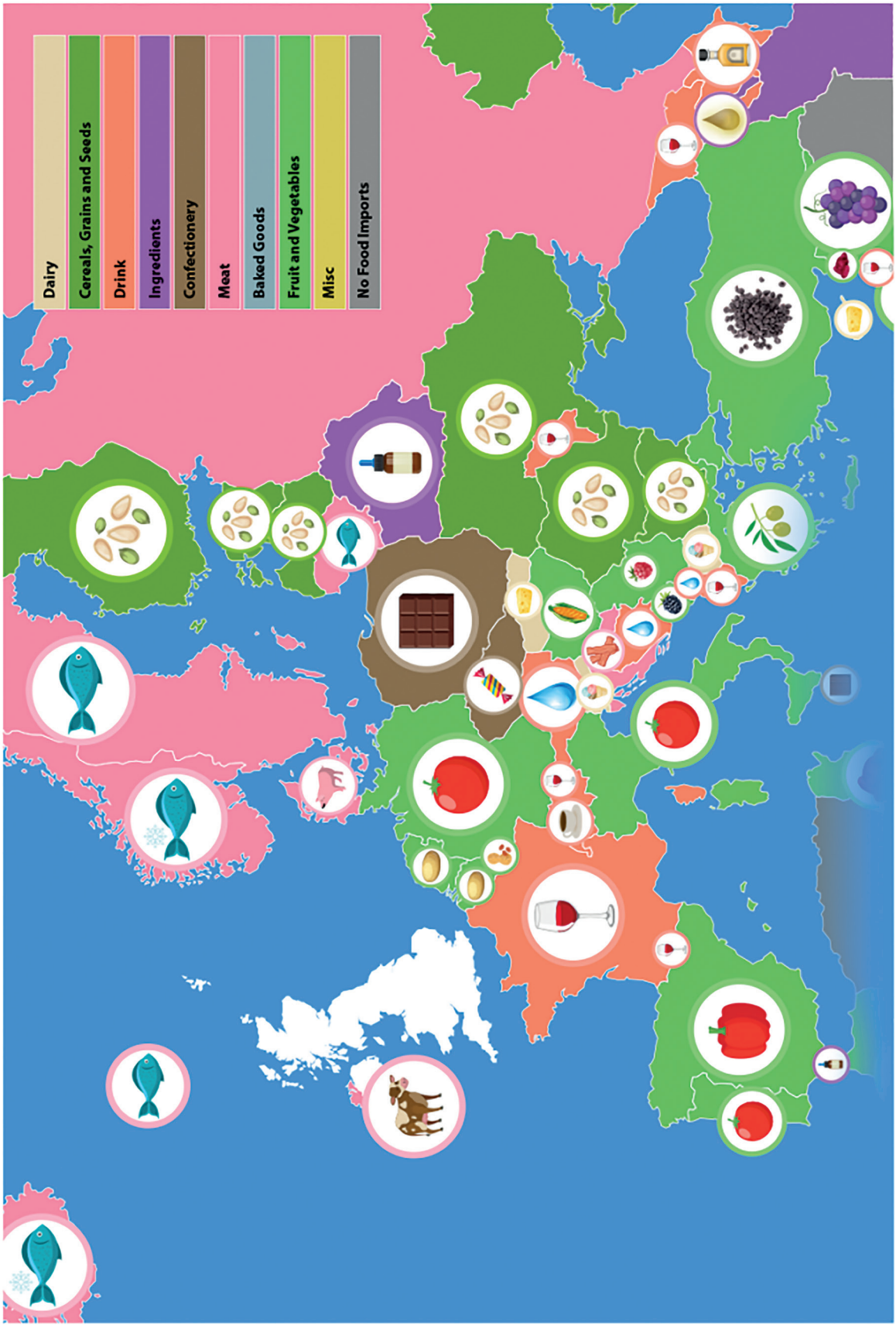

Fig. 5 The biggest single food item imported into the UK from countries in Europe

BLANK PAGE

OCR
Oxford Cambridge and RSA

Copyright Information

OCR is committed to seeking permission to reproduce all third-party content that it uses in its assessment materials. OCR has attempted to identify and contact all copyright holders whose work is used in this paper. To avoid the issue of disclosure of answer-related information to candidates, all copyright acknowledgements are reproduced in the OCR Copyright Acknowledgements Booklet. This is produced for each series of examinations and is freely available to download from our public website (www.ocr.org.uk) after the live examination series.

If OCR has unwittingly failed to correctly acknowledge or clear any third-party content in this assessment material, OCR will be happy to correct its mistake at the earliest possible opportunity.

For queries or further information please contact The OCR Copyright Team, The Triangle Building, Shaftesbury Road, Cambridge CB2 8EA.

OCR is part of Cambridge University Press & Assessment, which is itself a department of the University of Cambridge.

© OCR 2022